ENCONTRANDO ÁNGULOS CON LAS FUNCIONES TRIGONOMÉTRICAS

PRÁCTICA

I PARTE. Encuentre el valor de incógnita utilizando las funciones trigonométricas.

1
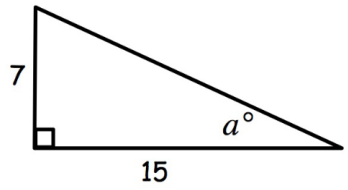

2
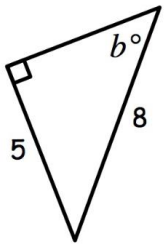

3
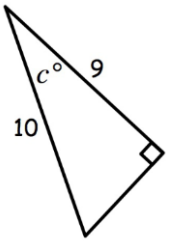

4
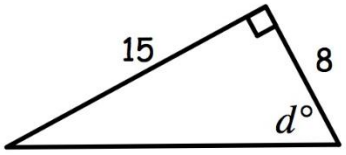

5
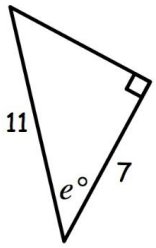

6
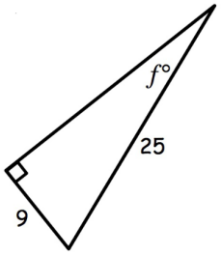

7
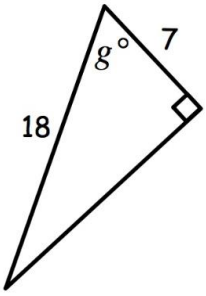

8
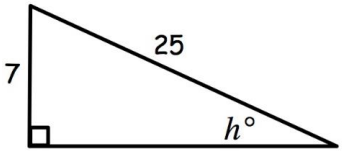

9
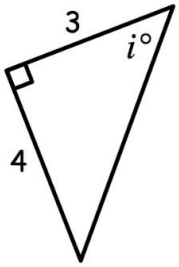

10
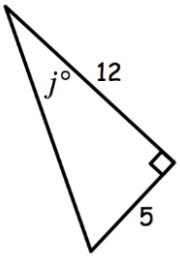

11
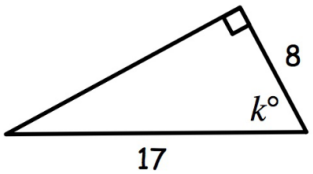

12
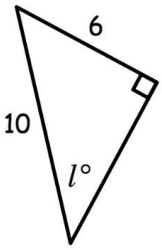

13
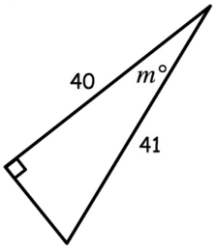

14
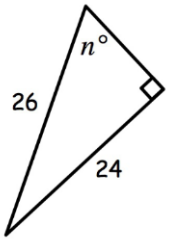

RESPUESTAS:

1	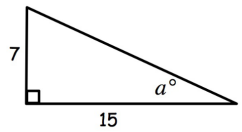	**25**	2	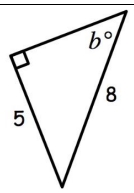	**38.7**	3	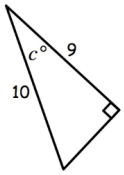	**25.8**
4	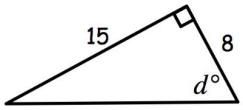	**61.9**	5	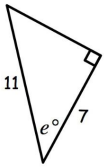	**50.5**	6	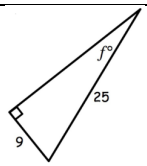	**21.1**
7	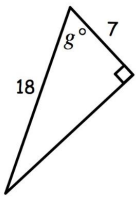	**67.1**	8	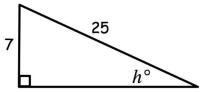	**16.3**	9	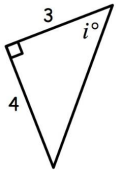	**53.1**
10	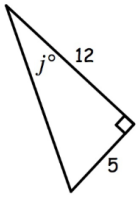	**22.6**	11	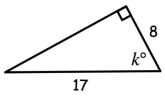	**61.9**	12	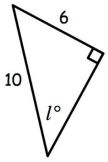	**36.9**
13	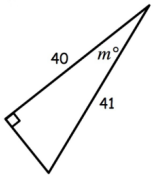	**12.7**	14	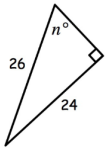	**67.4**			