ENCONTRANDO LADOS CON LAS FUNCIONES TRIGONOMÉTRICAS

PRÁCTICA

I PARTE. Encuentre el valor de incógnita utilizando las funciones trigonométricas.

1	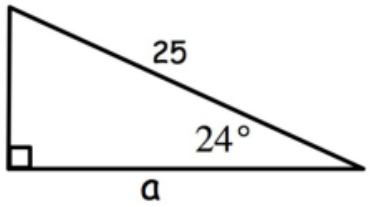	2	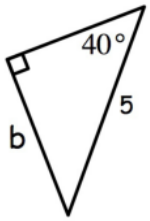	3	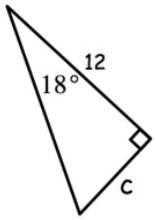
4	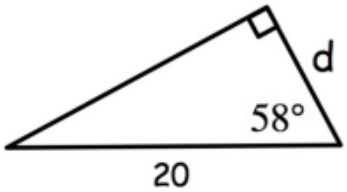	5	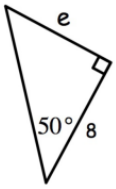	6	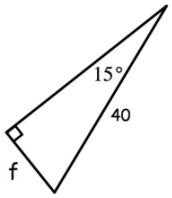
7	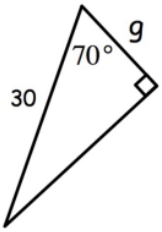	8	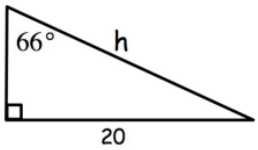	9	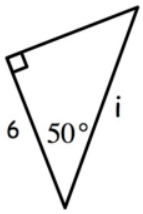
10	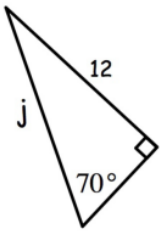	11	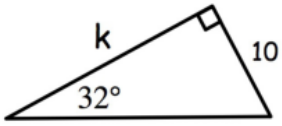	12	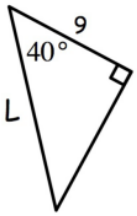
13	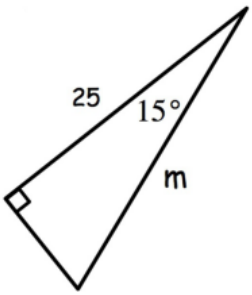	14	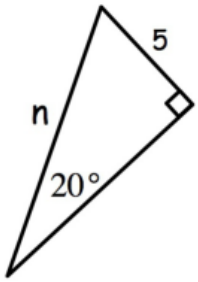		

RESPUESTAS:

1	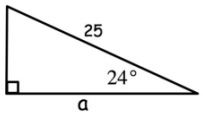	**22.8**	2	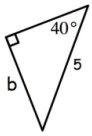	**3.2**	3	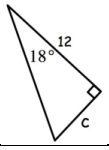	**3.9**
4	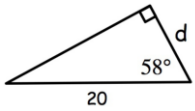	**10.6**	5	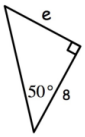	**9.5**	6	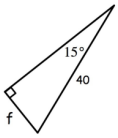	**10.4**
7	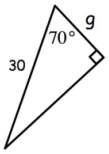	**10.3**	8	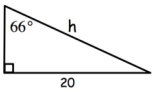	**21.9**	9	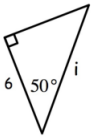	**9.3**
10	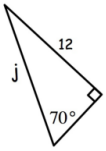	**12.8**	11	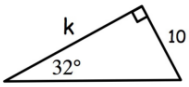	**16**	12	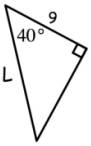	**11.7**
13	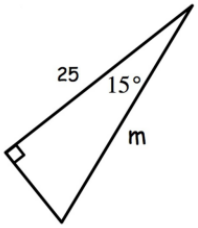	**25.9**	14	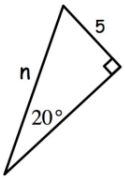	**14.6**			